Thakur Educational Trust's (Regd)

THAKUR VIDYA MANDIR HIGH SCHOOL & JUNIOR COLLEGE

III Terminal Examination 2016-17

Subject : E.V.S - I

Std : IV **Marks : 48**

Date : 10 / 04 / 2017 **Time: 2hrs**

QI. A.Fill in the blanks : (6)

1) Substances like salt and sugar _____ after sometime when added to water .
2) We use different _____ to show the elements of the environment on a map .
3) Children with special needs also have the right to _____.
4) Obtaining or sending various types of information is called _____.
5) Persons who cannot hear use the _____ language.
6) If we _____ each other, we can succeed in anything.

QI.B. Match the columns : (5)

A	B
1) Talukas, districts	a) nature-made
2) Sea-water	b) 1st May
3) Local administration	c) man-made
4) Waterfall	d) salty
5) Maharashtra day	e) local government

QI.C. Write true or false : (4)

1) Oil floats on water. _____
2) It is essential to give scale on a map. _____
3) The Sahyadri Mountain is in the eastern part of Maharashtra . _____
4) The girls do not have a right to the joy of learning._____

QII.A.Name the following : (5)

1) An instrument used for observing tiny micro-organisms.
2) One man-made thing.
3) The highest peak in Maharashtra.
4) It is used for transport in desert areas.
5) A wall constructed on a flowing river to store its water.

QII. B. Guess who? (4)

1) It works to ensure the all-round development of the students._____
2) A person who needs to use Braille script._____
3) She is an expert Bharatnatyam dancer._____
4) The organization that praised India's achievement of eradicating polio._____

QII.C. Answer in one sentence each: (4)

1) What has to be done to set up new colonies?
2) Why are rules made?
3) What is meant by natural goods?
4) What is the responsibility of the local government?

QII.D. Write the difference between : **(2)**

Hailstorm and snowfall

QIII.A. Answer in 2 to 3 sentences each: **(6)**

1) What are the damages created by floods?
2) Give brief information about modern means of transport.
3) What is management?

QIII.B. Answer in brief: **(8)**

1) What are the serious damages created by tsunami?
2) What are the ill-effects of cutting down trees in cities?
3) Explain the importance of pipelines.
4) Write in brief about mot.

QIII.

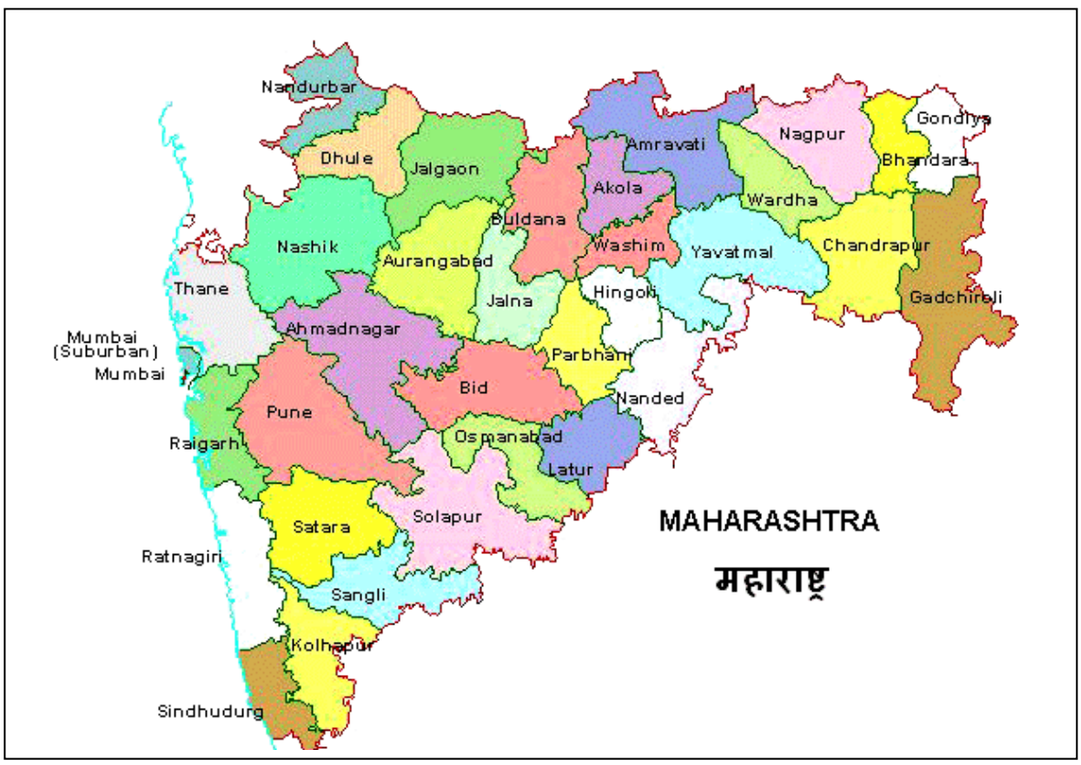

C. Observe the given map of Maharashtra and answer the following questions : **(4)**

1) Any two districts with hot water springs.
2) The area to the east of the Sahyadri mountain.
3) The mountain in the northen part of our state.

All the best

Thakur Educational Trust's (Regd.)

THAKUR VIDYA MANDIR HIGH SCHOOL & JUNIOR COLLEGE

III Terminal Examination 2016-17

Subject : EVS II

Std: IV **MARKS: 32**

DATE - 11/04/2017 **Time: 1hr 30mins**

Q IA) Fill in the blanks: **(6)**

1) _____ was the dream of Shivaji Maharaj.
2) The fort of Jinji is to the south of _____.
3) Shivaji built strong forts like Sindhudurg and _____.
4) Shivaji Maharaj inspected the troops at _____.
5) It was Aurangzeb's _____ birthday.
6) _____ was a great centre of trade in the Moghul Empire.

Q IB) Match the following: **(3)**

A	B
1) Abulhasan	a) named as Raigad
2) Netoji Palkar	b) sardar of Adilshah
3) Javali	c) Senapati
4) Rairi	d) Kutubshah of Golconda
5) Prataprao Gujar	e) original name of Mohammed Kulikhan
6) Bahlolkhan	f) 'tiger's hide – out'

Q IC) Name the following : **(6)**

1) Shivaji's family Goddess.
2) Commander – in – Chief of the infantry.
3) Envoy of English who attended Coronation ceremony.
4) Person who personally performed the wedding of Raiba.
5) Incharge of the Purandar fort.
6) Brother – in – law of Shivaji.

QIIA) Select the correct alternative and complete the sentence **(4)**

1) Shivaji's troops had orders not to .....
   a) look after the families
   b) follow Hindu religion
   c) trouble the subjects
   d) do any work

2) Shivaji appointed men of different caste and communities on the fort .....
   a) to destroy the fort
   b) to prevent act of sabotage
   c) to harm the subjects
   d) to rest in the fort

3) Morey's Javali was .....

a) covered with thick forest
b) covered with snow
c) in the south
d) in the north

Q IIB) Answer in one sentence: (6)

1) What was the creed of Shivaji Maharaj ?
2) What is meant by 'Chouthai' ?
3) What was the appeal made by Shivaji Maharaj to Vyankoji Raje ?
4) In whose hands was the Kondana fort ?
5) When did Shivaji Maharaj die ?
6) What were the main divisions of Shivaji army?

Q IIIA) Give reasons: (3)

1) The health of Shivaji Maharaj broke down.
2) Shivaji Maharaj punished the traitors.

Q IIIB) Answer in brief: (4)

1) Write about Guerrilla warfare.
2) How is Shivaji Maharaj's life an unending source of inspiration?

All the best

ठाकुर विद्या मंदिर हायस्कूल एण्ड ज्युनियर कॉलेज
तृतीय सत्र परीक्षा – **2016 –17**

विषय – हिन्दी | अंक – **30**

दिनांक : **08.04.2017** | कक्षा – चौथी | समय : **1** घंटा **30** मिनट

प्र. 1अ) रिक्त स्थानों की पूर्ति कीजिए : **3**

1) मेरा मैदान _____ का घर है।

2) आशा _____ में नानी के घर गई।

3) ता–ता _____ करे चाँदनी।

ब) निम्नलिखित वाक्य किसने –किससे कहे हैं ? (कोई दो) **2**

1) "मगरमच्छ भाई तुम तो यह भी नहीं जानते कि लकडी कैसी होती है।"

2) "तुम पाठशाला अवश्य जाओ और साथ में खाने के लिए केले ले जाओ। शाम तक मेरा बुखार उतर जाएगा।"

प्र. 2. निम्नलिखित प्रश्नों के उत्तर एक पूर्ण वाक्य में लिखिए । **4**

1) गुडिया किस प्रकार नाच रही है ?

2) साकीब ने क्या कहा ?

3) कागज किससे बनता है ?

4) भारतमाता के कौन – कौन से अभिमान हैं ?

प्र. 3. निम्नलिखित प्रश्नों के उत्तर तीन –चार पंक्तियों में लिखिए : **4**

1) निर्मल ने किस प्रकार से अपनी माँ का ख्याल किया ?

2) नानी और आशा चादर खोजने निकले तो क्या देखा ?

प्र. 4.अ) नीचे दिए गए शब्दों के समानार्थी शब्द लिखिए । (कोई दो) **2**

1) हवा – 2) ध्यान – 3) जंगल –

ब) नीचे दिए गए शब्दों के विरूद्धार्थी शब्द लिखिए । (कोई दो) **2**

1) समाप्त 2) बीमार 3) एक

प्र.7 क) लिंग बदलिए । **1**

1) गायक 2) मौसा

स) वचन बदलो । **1**

1) बिल्ली 2) उस

द) नीचे दिए गए वाक्यों में संज्ञाओ को रेखांकित कीजिए। 2

1) ताजमहल बनाने में बीस साल लगे थे।

2) सुमन एक सुंदर लडकी थी।

ल) नीचे दिए गए वाक्यों में सर्वनाम को रेखांकित कीजिए। 2

1) जो पढेगा, वो सफल होगा।

2) कौन आ रहा है?

प्र. **5**. गाय विषय पर **8 –10** पंक्तियों में निबंध लिखिए। **3**

प्र. **6**. नीचे दिए गए अंग्रेजी अंको को हिन्दी अंको और शब्दों में लिखिए । **2**

अंग्रेजी अंक		हिंदी अंक	हिंदी शब्द
1)	26	_____	_____
2)	50	_____	_____

शुभकामनाएँ

ठाकुर विदया मंदिर हायस्कूल ॲण्ड ज्युनियर कॉलेज

तृतीय सत्र परीक्षा – **2016-17**

विषय – मराठी | गुण – **30**

दिनांक : **05.04.2017** | इयत्ता – चौथी | वेळ – **1** तास **30** मि.

प्र. 1ला. रिकाम्या जागा भरा. (Fill in the blanks) **2**

1) तिंबून तिंबून _____ मळतो.

2) झुगीची आई _____ पाणी आणायला गेली.

प्र. 2रा. खालील प्रश्नांची उत्तरे एका शब्दात लिहा. (Answer in one word) **4**

1) पशुपक्ष्यांना कोणती कला अवगत असते ?

2) नवीन कपडे कोणी घातले होते ?

3) कवीच्या घरी काय आणणार आहेत ?

4) सुहासच्या वाचनालयासाठी कोणी पुस्तके आणली होती ?

प्र. 3 रा. कोण कोणास म्हणाले ते लिहा.(Who said to whom?) **3**

1) " चल ना रे खेळायला. "

2) " केव्हा येणार चालायला तुला ? "

3) " आजारपण येणार नाही कधी. "

प्र.4था. अ) खालील मराठी शब्दांचे अर्थ इंग्रजीत लिहा. **2**

(Write the meaning of the following word in English)

1) बदाम - _____

2) देश - _____

ब) खालील इंग्रजी शब्दांचे अर्थ मराठीत लिहा. **2**

(Write the meaning of the following word in Marathi)

1) carrot - _____

2) medicine - _____

प्र. 5वा. खालील प्रश्नांची उत्तरे एका वाक्यात लिहा. (Answer in one sentence) **5**

1) वर्तमानपत्रात कशाकशाची माहिती येते ?

2) मुलांसाठी टमाटयाचे खास काय बनवले जाते ?

3) झुगी कोठे रहात होती ?

4) बाबा आईला काय म्हणाले ?

5) कवी कुठले मित्र जोडणार आहे ?

प्र. **6**वा अ) खालील शब्दांना समानार्थी शब्द लिहा. (Write synonyms) **2**

1) काळजी – _____ 2) सावली – _____

ब) खालील शब्दांना विरूद्धार्थी शब्द लिहा. (Write opposite) **2**

1) तोडणे x _____ 2) कमी x _____

क) वचन बदला. (Write singular or plural) **2**

1) फळ – _____ 2) चेहरा – _____

ड) खालील तक्ता पूर्ण करा (लिंग) (Complete the table) (Gender) **2**

(दरवाजा, खिडकी, झाड, फळा)

तो	ती	ते

प्र. **7**वा. निबंध लिहा (Write Essay) **4**

माझी आवडती भाजी

हार्दिक शुभेच्छा

चौथी – गणित (इंग्रजी माध्यम)

Maharashtra Vidya Pradhikaran, Pune-30

Pragat Shaikshanik Maharashtra

Educational Achievement Test

Summative Evaluation 2 : 2016-17

Standard : Fourth - Subject : Mathematics (Written)

Name of the Student : _____

Name of the School : _____

Cluster : _____ **Taluka :** _____ **District :** _____ **Date :** / 04 / 2017

Roll No. : ☐ **Div. :** ☐ **Marks obtained :** ☐

Teacher's Signature : _____ **Written marks :** 30

Each question carries one mark. Solve all questions.

Q. 1) Write in words.

421 _____

Q. 2) Write in numerals.

Six hundred thirty two ☐

Q. 3) Write the expanded form.

508 = ☐ + ☐ + ☐

Q. 4) Write in Devnagari number sign.

8 ☐

Q. 5) Add..

	H	T	U
	2	4	6
+		4	2

Q. 6) Subtract.

	H	T	U
	4	4	2
−	2	0	1

Q. 7) Virat scored 157 runs in the first match and 168 runs in the second match. How many runs did he score altogether in both the matches ?

Q. 8) Subtract.

	TTh	Th	H	T	U
	5	4	5	4	0
−		2	8	3	0

Q. 9) In a school, the 'Sports Festival' started on 7th November and ended on 10th November. For how many days was the festival going on ?

[ ] Days

Q. 10) Divide.

$9 \overline{)\,59}$

Quotient ☐ remainder ☐

Q. 11)

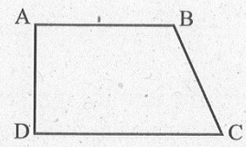

Write the number of sides of the given figure.

Number of sides ☐

Q. 12)

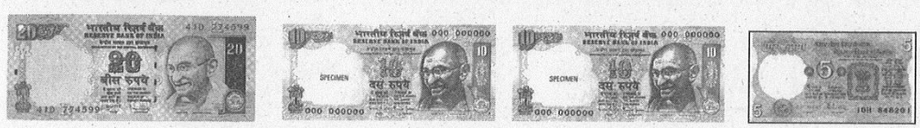

Observe the given notes and write the total amount in the box.

Total amount is ☐ Rupees

Q. 13) Add.

	TTh	Th	H	T	U
	5	4	7	0	2
+			4	1	8

Q. 14) Population of one village is 5,840. Out of them 2,904 are women. What is the number of men in the village ?

Q. 15)

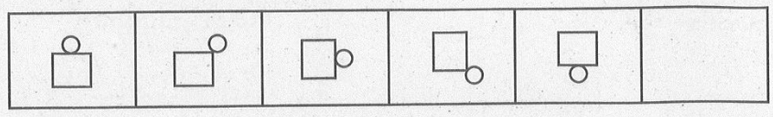

Complete the pictorial pattern.

Q. 16) Complete the pattern of numbers.

212	222	232	242	

For Q. No. 17 and 18 : The number of different plants in a garden are given in the following table. Observe the table and answer the questions. **(Scale : 1 Picture = 5 plants)**

Types of Plants	**Plants**
Rose	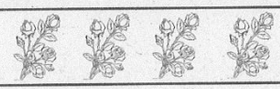
Jasmine	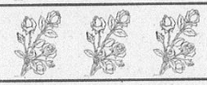
Marigold	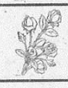

Q. 17) Find the number of rose plants in the garden ?

Q. 18) By how much, are the number of Jasmine plants more, than the number of Marigold plants ?

Q. 19) Write proper number in the box.

1540 metre = ☐ km. ☐ metre

Q. 20) Amit bought 1 kilogram Brinjal, half kilogram Tomatoes and a quarter of a kilogram Bitter-guard. How many kilograms of vegetables did he buy altogether ?

Q. 21)

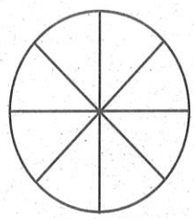

Colour $\frac{3}{8}$ th part of the figure with pencil.

Q. 22) Encircle the smaller fraction.

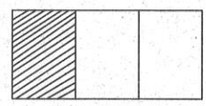

$\frac{1}{3}$

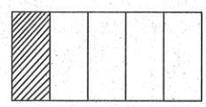

$\frac{1}{5}$

Q. 23)

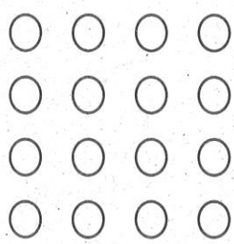

Colour the quarter part of the given group of things.

Q. 24) Multiply.

$$\begin{array}{r} 242 \\ \times \quad 3 \\ \hline \end{array}$$

Q. 25)

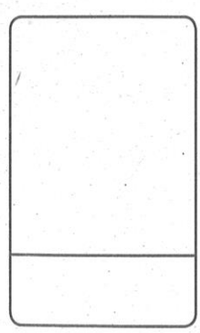

Multiply using Lattice method.

18×14

×	10	8
10		
4		

$18 \times 14 =$ ☐

Q. 26) Cost of one shirt is ₹ 160. Find the cost of 5 such shirts.

Q. 27) Multiply.

$$\begin{array}{r} 342 \\ \times \quad 25 \\ \hline \end{array}$$

Q. 28) Divide.

$$7 \overline{)\,847}$$

Q. 29) In a garden 120 saplings are planted in 8 rows. If the number of saplings in each row are equal, then how many saplings are planted in each row ?

Q. 30) 56 Jujube (Ber) are distributed equally among 4 children. How many Jujube (Ber) each child will get ?

प्रथम भाषा : इंग्रजी – इयत्ता : चौथी

Maharashtra Vidya Pradhikaran, Pune-30

Pragat Shaikshanik Maharashtra

Educational Achievement Test

Summative Evaluation 2 : 2016-17

Standard : Fourth - Subject : English (Written)

Name of the Student : _____

Name of the School : _____

Cluster : _____ **Taluka :** _____ **District :** _____ **Date :** / 04 / 2017

Roll No. : [ ] **Div. :** [ ] **Marks obtained :** [ ]

Teacher's Signature : _____ **Written marks :** [30]

Q. 1. Listen and Write. (5 Marks)

1) _____ 2) _____

3) _____ 4) _____

5) _____ 6) _____

7) _____ 8) _____

9) _____ 10) _____

Read the given passage.

Once upon a time, the king of Russia decided to hold a grand feast. He invited princes, rich merchants, brave warriors and all the important people in his kingdom. On the night of feast, the king and his guests sat together at a long table. They were very happy.

Suddenly, a huge animal burst into the hall. It was a horrible looking dragon. It was as tall as a tree, as broad as a house, with teeth like spikes and claws like knives. Red, hot flames shot forth from his mouth and black smoke from his nostrils. He loved to be a spoilsport and a killjoy. He walked straight and pushed himself between the king and the queen. Now, everyone stopped talking. Everyone was scared.

Now answer the following questions. (5 Marks)

Q. 2. Who had decided to hold a grand feast ? (1 Mark)

(Circle the correct answer.)

a) rich merchants

b) the king of Russia

c) the dragon

Q. 3. Why were all the invitees happy ?(Circle the correct answer.) (2 Marks)

a) because they were organizers of a grand feast.

b) because they were going to spoil the grand feast.

c) because they were going to enjoy the grand feast.

Q. 4. Why was everyone scared ? (2 Marks)

_____

_____

_____

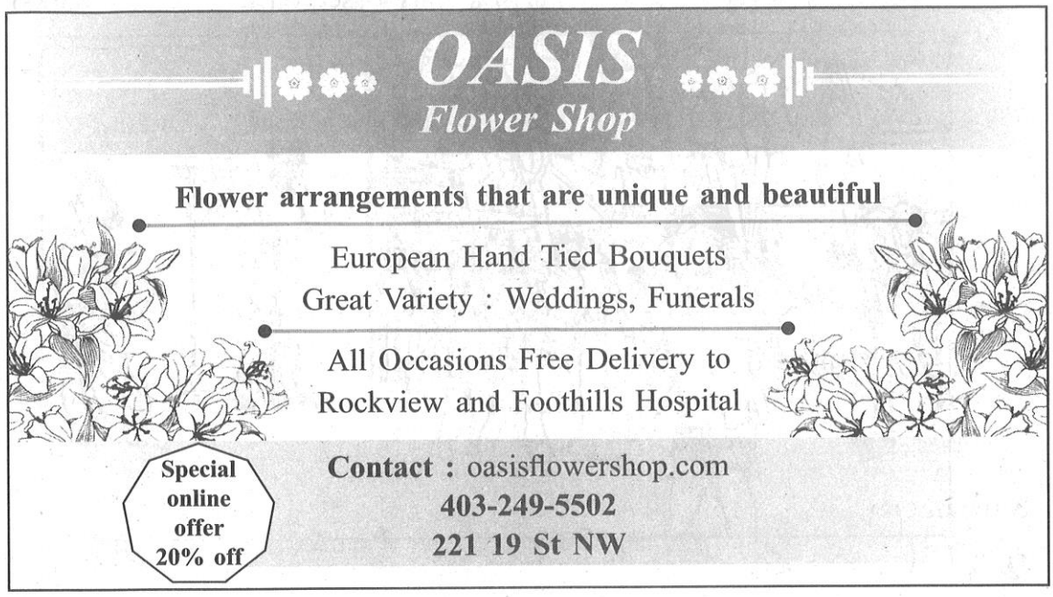

Read the given advertisement.

Now answer the following questions.

Q. 5. It is an advertisement of _____

(Circle the correct answer.) (1 Mark)

a) Flower Pot b) Flower Shop c) Foothills Hospital

Q. 6. Where is free delivery available ? (Circle the correct answer.) (2 Marks)

a) Rockview and Foothills Hospital

b) Seaview and Foothills Hospital

c) Rockview and Topview Hospital

Q. 7. How can one get the special offer ? (2 Marks)

_____

_____

_____

Q. 8.

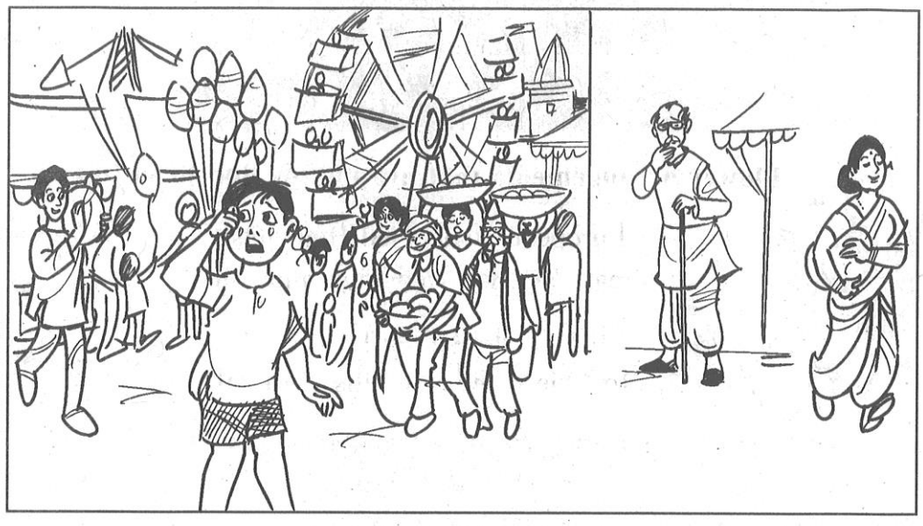

Observe the given picture. Develop a story based on it. (5 Marks)

Q. 9. Read the given sentences. (2 Marks)

a) A dove flew onto my windowsill. (dove - a small pigeon)

b) Ravi dove into the swimming pool. (dove - plunge into water)

Like this, consider the word 'bow'. Think its two different meanings and frame two sentences.

_____

_____

_____

_____

Q. 10. Frame a sentence using the phrase 'to look into'. (1 Mark)

_____

Q. 11. Do as directed.

a) Replace the underlined word with the word given in the bracket. Rewrite the sentence making appropriate changes. (1 Mark)

The loaf of bread is used for making sandwiches. (loaves)

_____

b) Punctuate the following sentence and rewrite it. (1 Mark)

Anand exclaimed, "how beautiful these flowers are"

_____

Q. 12. Develop a story based on the given situation. (5 Marks)

Today Sameer was very happy as his teacher shared a beautiful moral story. While returning back home, he happened to see a blind man struggling to cross the road. Sameer remembered the moral story....